Number Shape Addition to 20

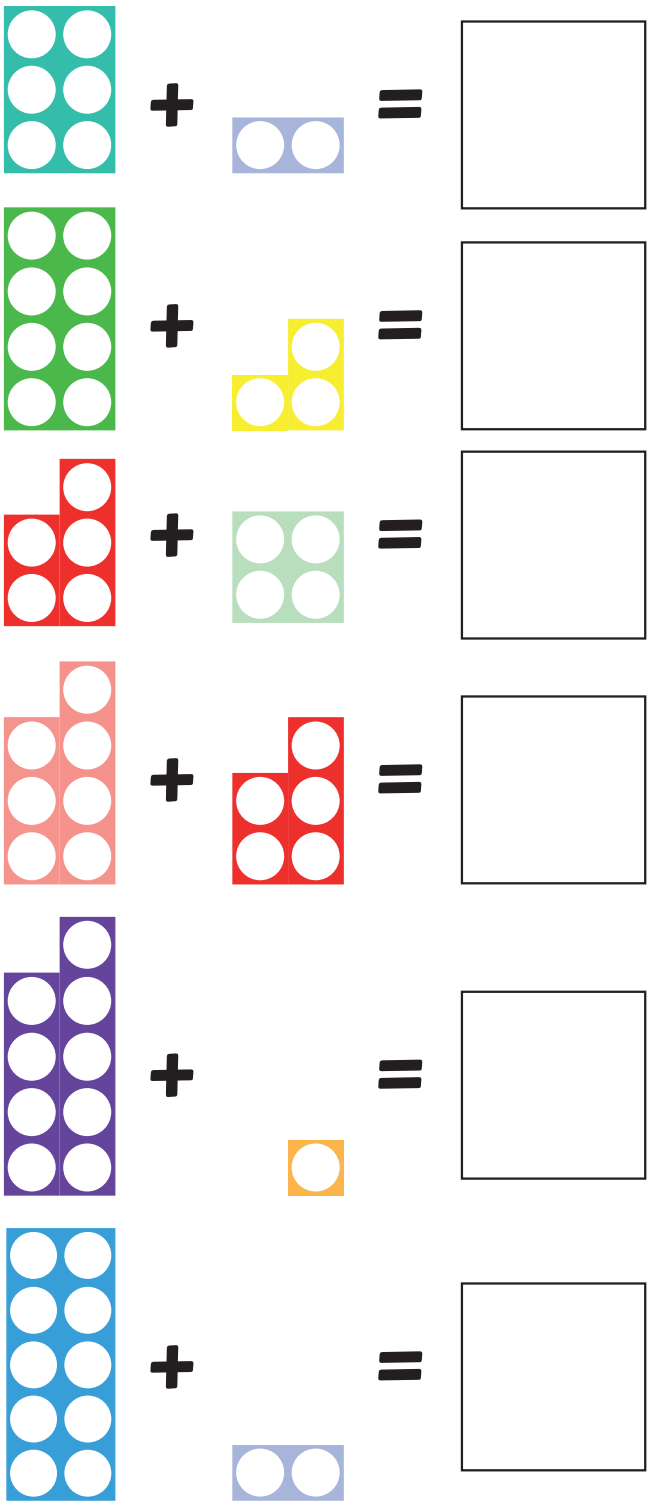

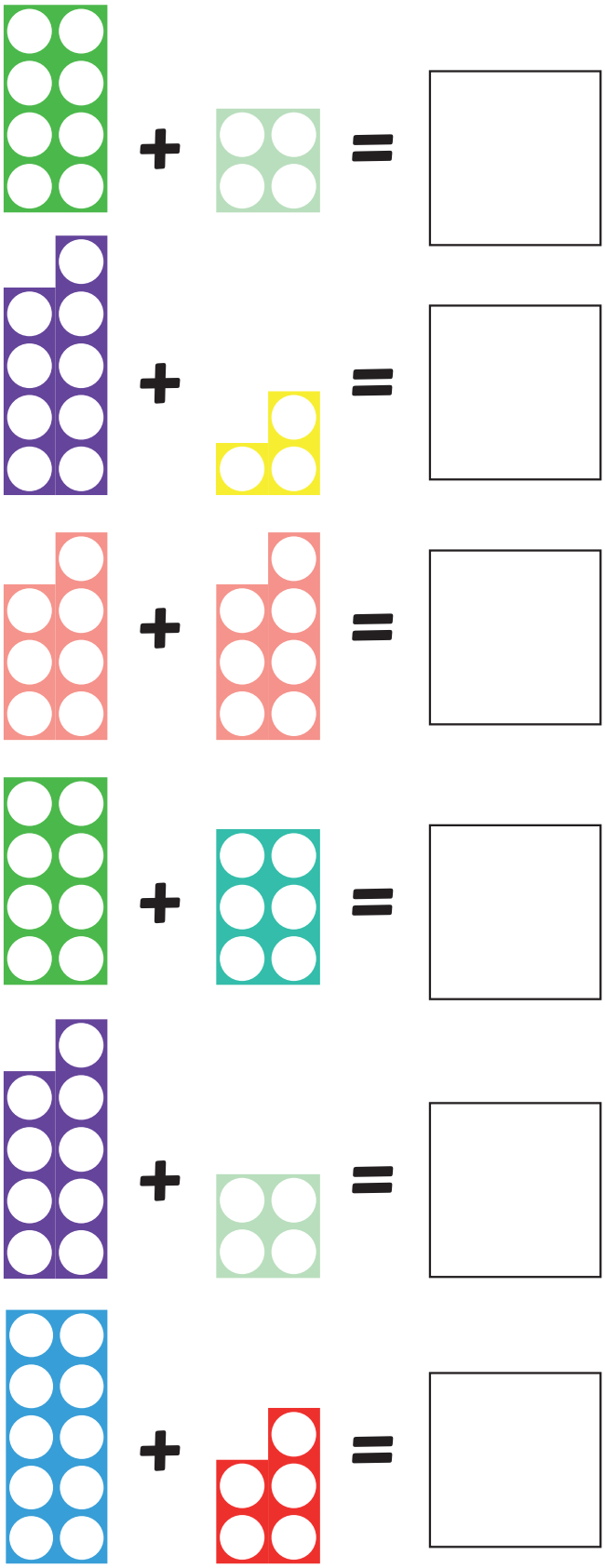

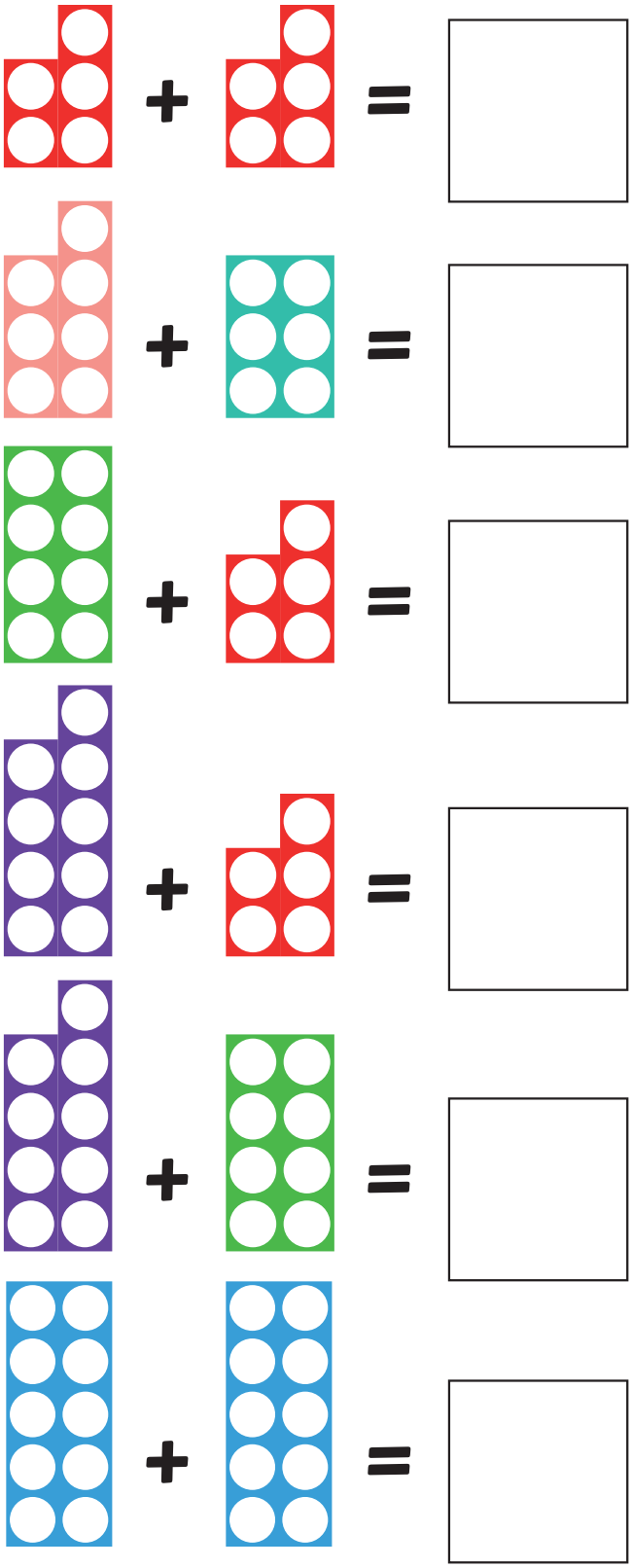

Use the number shapes to work out the answers to each addition question.